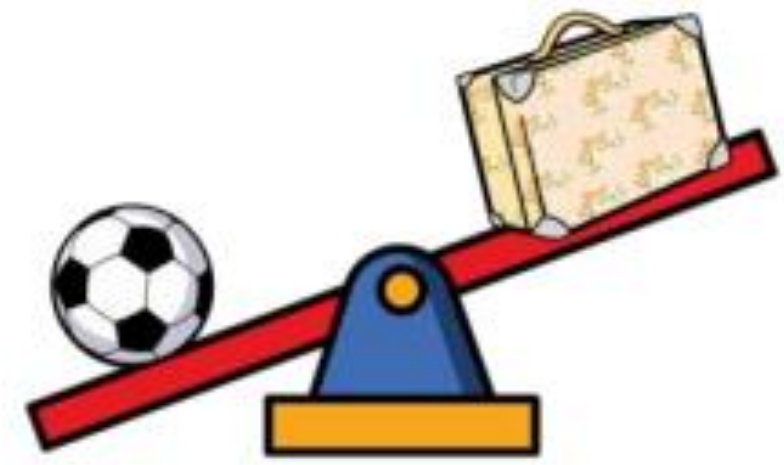

Complete the sentences.

The ball is _____ than the suitcase.

Circle the correct word

heavier lighter

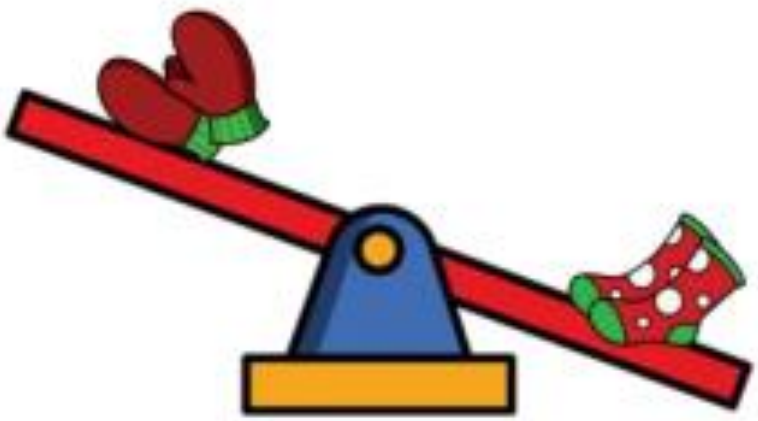

Complete the sentences.

The gloves are _____ than the socks.

Circle the correct word

heavier lighter

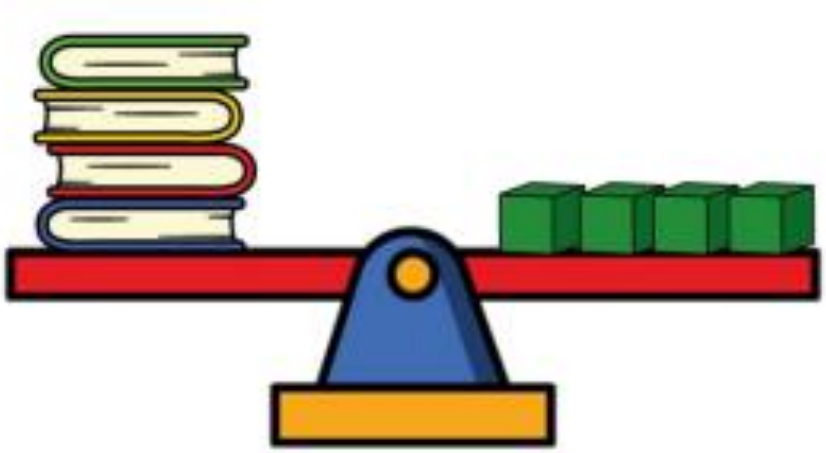

Mo is weighing books.

Tick the correct sentences.

4 books weigh the same as 4 blocks. ☐

4 books weigh more than 4 blocks. ☐

3 books weigh the same as 4 blocks. ☐

Colour the glasses to make the statements correct.

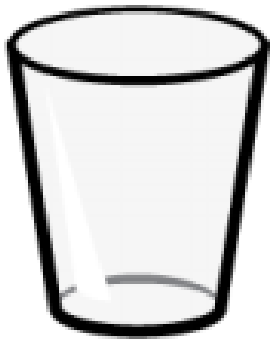

The glass is almost full.

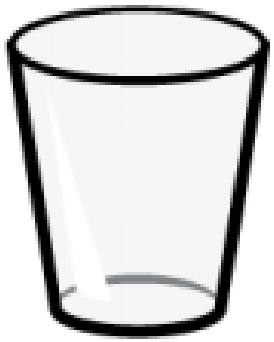

The glass is full.

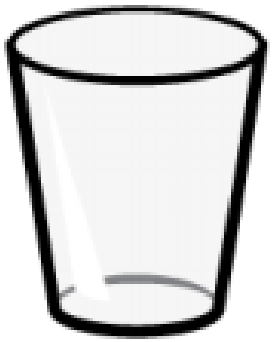

The glass is empty.

Alex is weighing beanbags.

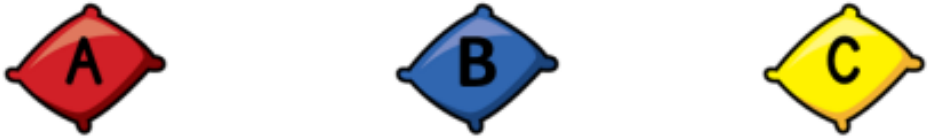

Beanbag A Beanbag B Beanbag C

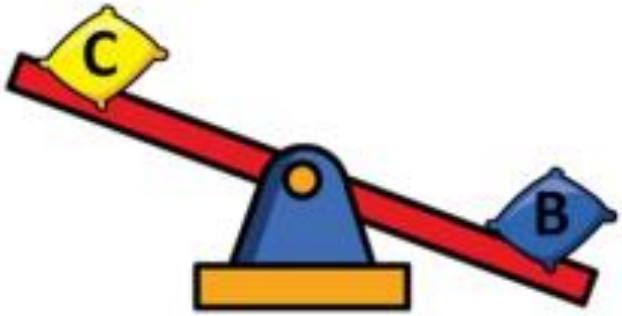

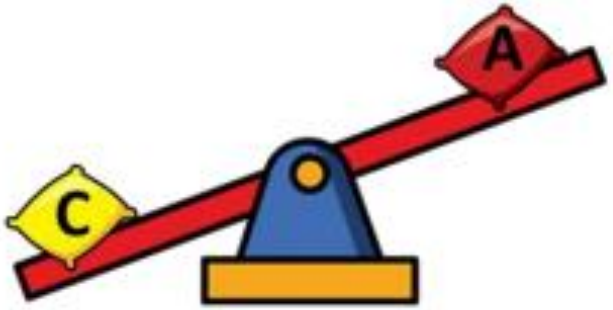

Place the beanbags in order from lightest to heaviest.

_____ _____ _____

Lightest Heaviest

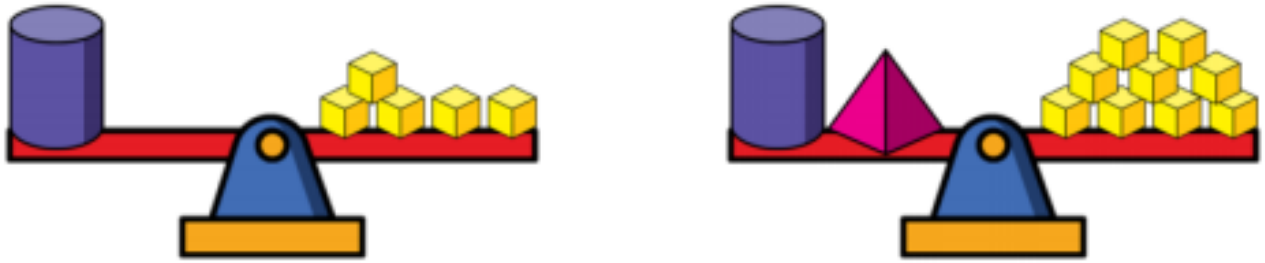

What is the mass of the pyramid?

____ Cubes

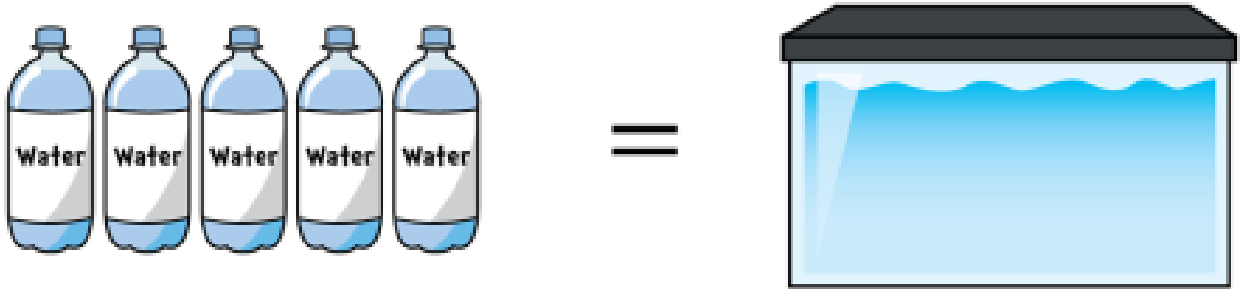

It takes 5 bottles of water to fill 1 fish tank.

How many 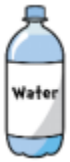 will it take to fill 2 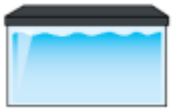 ? _____

How many 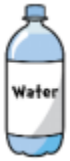 will it take to fill 3 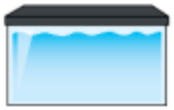 ? _____

How many 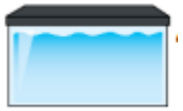 can be filled with 20 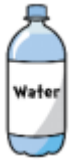 ? _____