Year 3

Multiplication and Division

Name _____

1

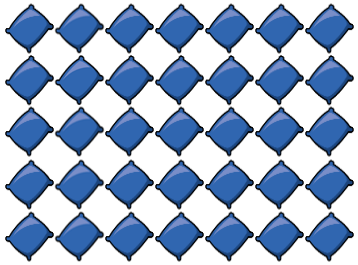

Use the array to complete the number sentences.

$\square \times \square = \square$

$\square \times \square = \square$

$\square \div \square = \square$

$\square \div \square = \square$

2 marks

2 A shop has 32 apples.
They are put into 8 equal groups.
How many apples are in each group?

_____ apples

1 mark

3

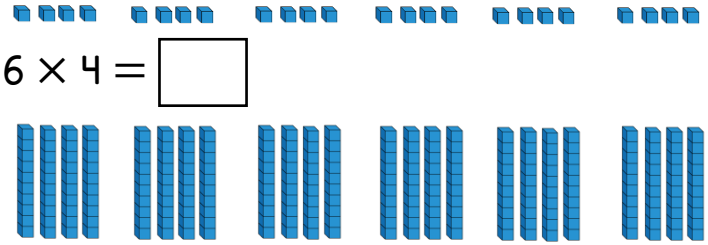

Use the diagrams to help you.

$6 \times 4 = \square$

$6 \times 40 = \square$

2 marks

4 Complete the calculation.

Tens	Ones
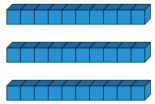	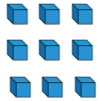

	T	O
	1	3
×		3

1 mark

5

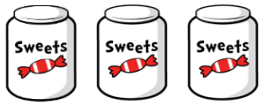

There are 4 jars of sweets.
Each jar has 23 sweets.

How many sweets are there altogether?

	T	O
×		

_____ sweets

1 mark

6 Evie has calculated 21 × 4
Her answer is 804
Explain her mistake.

	T	O
	2	1
×		4
8	0	4

1 mark

7 Work out 37 × 5

2 marks

8 Calculate 96 ÷ 3 = ☐

1 mark

Use the place value grid to help.

Tens	Ones
10 10 10	1 1
10 10 10	1 1
10 10 10	1 1

Calculate 84 ÷ 4 = ☐

1 mark

9

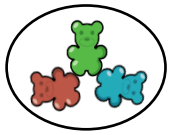

Amir makes groups of 3 gummy bears.

He makes 7 groups and has 2 bears left over.
How many gummy bears does he have altogether?

_____ gummy bears

1 mark

10 There are 25 green cubes in a box.
There are 5 times as many blue cubes than green cubes in the box.
How many cubes are there **altogether**?

_____ cubes

2 marks

Circle how confident you feel with multiplication & division.

1	2	3	4	5
Not confident				Very confident