2D Shapes I Spy and Add to 10

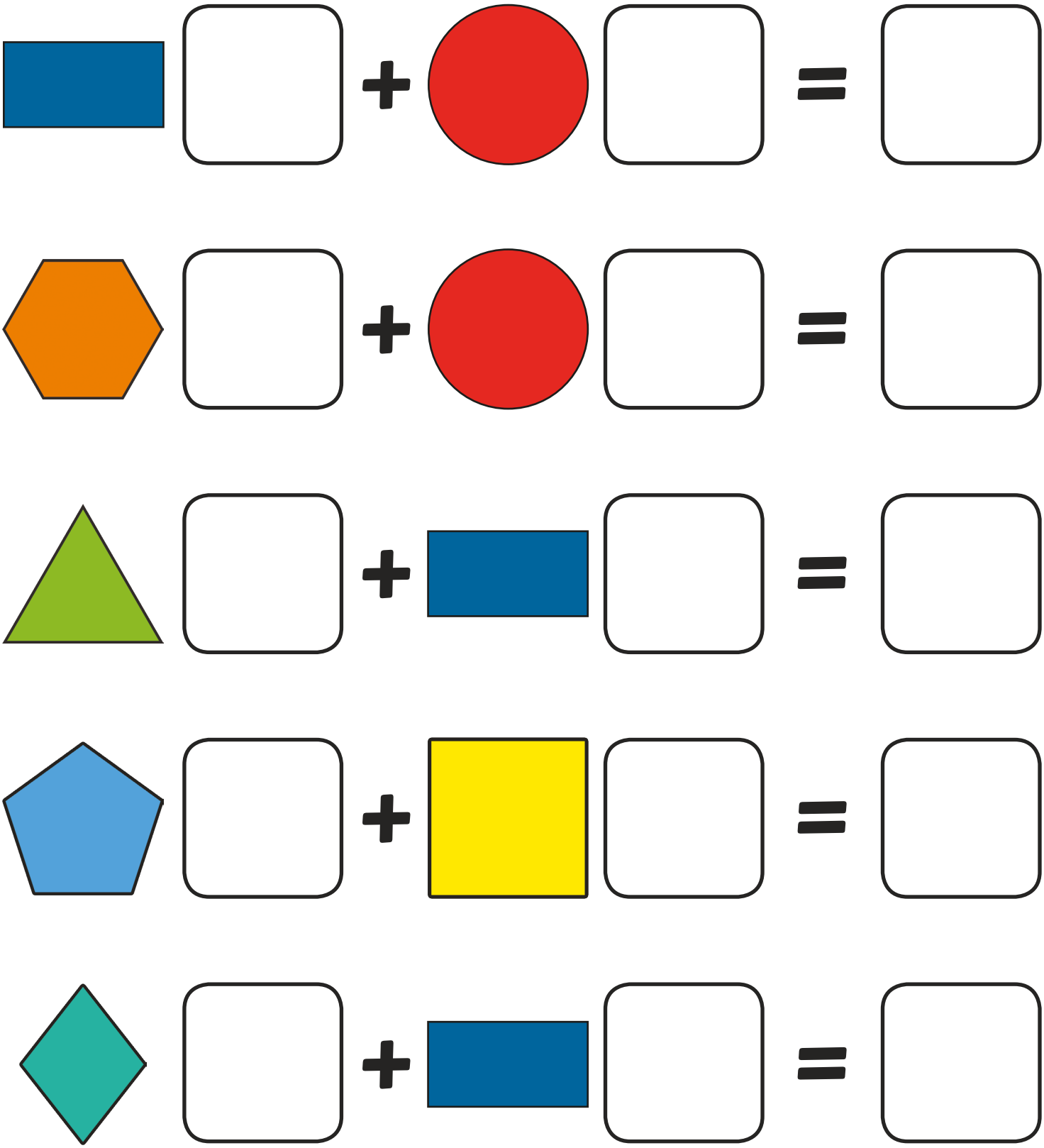

Count the number of each type of 2D shape needed in the addition number sentence. Write the numbers in the boxes to create and then solve an addition number sentence.

visit twinkl.com